P6: Global Patterns in Green-Up and Green-Down

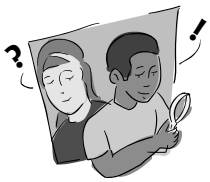

Purpose

To investigate the annual cycle of plant growth and decline using visualizations and graphs

Overview

Students will analyze visualizations and graphs that show the annual cycle of plant growth and decline. Students will explore patterns of annual change for the globe and each hemisphere in several regions that have different land cover and will match graphs that show annual green-up and green-down patterns with a specific land cover type. The activity begins with a class discussion and then students work in small groups and come together again to discuss their findings.

Student Outcomes

Ability to use visualizations to analyze patterns

Understanding relationships between visualizations and graphs

Ability to describe global, hemispheric, and regional patterns of land cover growth

Science Concepts

Physical Sciences

Sun is a major source of energy for changes on the Earth's surface.

Earth and Space Sciences

Weather changes from day to day and over the seasons.

Seasons result from variations in solar insolation resulting from the tilt of the Earth's rotation axis.

The sun is the major source of energy at Earth's surface.

Life Sciences

Organisms can only survive in environments where their needs are met.

Earth has many different environments that support different combinations of organisms.

Organisms' functions relate to their environment.

Organisms change the environment in which they live.

Humans can change natural environments.

Plants and animals have life cycles.

Ecosystems demonstrate the complementary nature of structure and function.

All organisms must be able to obtain and use resources while living in a constantly changing environment.

Populations of organisms can be categorized by the function they serve in the ecosystem.

Sunlight is the major source of energy for ecosystems.

The number of animals, plants and microorganisms an ecosystem can support depends on the available resources.

Humans can change ecosystem balance.

Energy for life derives mainly from the sun.

Living systems require a continuous input of energy to maintain their chemical and physical organizations.

Scientific Inquiry Abilities

Analyzing visualizations for important patterns in seasonal change

Solving a problem using data in a visualization

Comparing across multiple variables

Using evidence from graphs and visualizations to characterize ecosystems

Use appropriate tools and techniques.

Develop explanations and predictions using evidence.

Recognize and analyze alternative explanations.

Communicate results and explanations.

Note: Similar skills for the local scale are taught in the GLOBE phenology protocols. The GLOBE training video *Remote Sensing* explains how scientists use remote sensing to determine land cover types.

Time

Two 45-minute class periods

Level

Middle, Secondary

Materials

Overhead projector and transparencies (4) or color visualization pages

Scissors for students to share

Work Sheet (2 pages) and flip book sheet

Wall map or atlas showing major topographic regions

Preparation

Make copies of the *Work Sheet*s for all of the student groups. Students can work in groups: recommended group size is 2-3.

Prerequisites

Experience working with visualizations. See Learning Activities *Learning to Use Visualizations: An Example with Elevation and Temperature* and *Draw Your Own Visualization,* or the GLOBE Visualization Web Server.

Ability to read an X-Y graph

Familiarity with land cover types

Background

Plants have adapted their growth patterns to the local environment. Climate features such as temperature and amount of rainfall influence plant growth and dormancy. In many parts of the world, changes in plants can be observed as trees lose their leaves or sprout new growth. When plants sprout new growth we call it green-up; when they lose their leaves it is called green-down.

Scientists study the seasonal cycles of plant growth to understand climate change. If climate conditions change, the length of plant growth cycles may differ from that observed in previous years. Vegetation vigor refers to the amount of growth that plants experience. The growing season is the period between spring growth (green-up) and fall decline (green-down). If global warming is occurring and affecting the Earth, scientists would expect to see earlier dates for spring green-up than in past years. Scientists study these changes using data from sensors on satellites that cover large regions of the Earth.

Global patterns in green-up and green-down follow the annual climate cycle. This means that just as summer in the Northern Hemisphere occurs during winter in the Southern Hemisphere, green-up happens in the North while green-down is happening in the South. The Northern Hemisphere experiences a more dramatic green-up and green-down than the Southern Hemisphere does. This trend also occurs with climate patterns; the Northern Hemisphere experiences much colder winters and hotter summers than the Southern Hemisphere does. The reason for this is that the Northern Hemisphere contains most of the land on Earth. Land is more easily heated and cooled than water.

Vegetation vigor can be examined at a local level by observing the changes in vegetation that occur seasonally. The *Phenology Protocols* explore this by tracking changes in plant growth. In order to understand changes in vigor at a global level, satellite data must be used. This activity uses visualizations of vegetation vigor

data that were collected by a sensor carried by a satellite. This sensor is called the Advanced Very High Resolution Radiometer (AVHRR) and is operated by the National Oceanic and Atmospheric Agency (NOAA). The vegetation vigor data collected by this sensor shows how much sunlight is being absorbed by plants for photosynthesis in contrast to the amount that is being reflected.

Unfortunately, the AVHRR measurements of vegetation vigor are not precise: the resolution of the data is 1 square kilometer. It is important, then, for GLOBE students to help scientists understand how good the AVHRR measurements are by collecting local data using the *Phenology Protocols*.

Visualizations of vegetation vigor help scientists understand how vegetation in different regions responds to the seasonal changes in weather. (Visualizations are combined with numerical data, in the form of a graph, of the average values per month.) Comparing vigor visualizations with ones showing different land covers in different regions can help scientists understand how different regions respond to the seasons.

What To Do and How To Do It

This activity can take up to two class periods depending upon the amount of introduction given and the length of the class discussions.

Day 1:

Conduct a class discussion to orient students to the visualizations and conduct an initial analysis of the difference in vegetation vigor over a year and the relationship between land cover types and vegetation vigor.

Day 2:

Divide students into small groups to analyze data in order to classify regions based on the change in the vegetation vigor over the year and to answer the *Work Sheet* questions.

Facilitate a class discussion during which the groups of students present their results and discuss the evidence they found for their conclusions.

In preparation for the class discussion, obtain copies of the color visualizations shown in Figures EA-P6-2 and EA-P6-3. Color copies are included in the hard copy of the *Teacher's Guide*. Color copies for printing onto transparencies or paper, or for projecting, can be obtained at the GLOBE Web site.

Step 1. Class Discussion

This activity uses both visualizations of data and graphs of data. Each visualization is based on a map of the continents. The first visualization, printed in Figure EA-P6-1 a, shows categories of land cover expressed using the MUC (Modified UNESCO Classification) System . For simplicity, some MUC classes are combined. The MUC classes of shrubland and barren land are represented as one class. All graminoid with trees classes (tall, medium-tall, and short) are also one category, Graminoid with Trees. Another MUC class, tropical mainly evergreen, is simply distinguished by its location: Tropical Forest. Finally, the MUC class Temperate Broad-leaved Deciduous is simply called Mixed Forest.

Each class is shown in a different color: tropical forest (blue-green), cultivated land (orange), graminoid with trees (brown), graminoid (yellow), mixed forest (green), shrubland and barren land (tan), and tundra (gray). Students should be familiar with the plants that grow in these land cover types. For each land cover type, a corresponding value for vegetation vigor in January and July can be seen in Figures EA-P6-2a and EA-P6-2b, respectively.

Initiate the class discussion by characterizing your local land cover type and discussing the seasonal changes observed in your local vegetation. How do different plants react to seasonal changes? Do all plants respond only to shorter daylight and colder temperatures? Do some react to periods of dryness? Discuss the major climate cycles in your area.

Next, orient students to the visualizations shown in Figures EA-P6-1 and EA-P6-2 as described in detail below. Figures EA-P6-2a and EA-P6-2b illustrate the seasonal extremes of vegetation vigor by showing values during January and July. Figure EA-P6-1b shows a visualization of the

difference in vegetation vigor between January and July to show the amount of seasonal change. Refer back to Figure EA-P6-1a to explain the observed seasonal variation by showing the type of land cover present in major regions.

Seasonal Extremes in January and July

1. Explain that the visualizations of vegetation vigor in Figure EA-P6-2 are drawn using shades of green so that higher numeric values (which correspond to more vegetation) are darker shades. Vegetation vigor values in this visualization range from less than 0.05 to greater than 0.68. In order to connect this number to concrete experience, ask students to suggest what types of land cover would be good to show extreme values of minimum and maximum vigor. Vegetation vigor for deserts is about 0.08 year round, and for a rainforest is about 0.50. Connect the vegetation vigor with land cover types using the visualization in Figure EA-P6-2a. High values of vigor are seen for the rain forests of South America (the "tropical forest" class colored blue-green). Low values are seen for the Saharan desert in Africa (a "shrubland and barren land" class colored tan).
2. Invite students to describe the major patterns that can be seen in the January and July visualizations of vegetation vigor. A wall map (for naming geographical regions) or atlas with a terrain feature map (for speculating on causes) can help.
   - In January most of the high values are found in the Southern Hemisphere, particularly in South America, Africa, and South Asia.
   - In July the mid-latitudes of the Northern Hemisphere show substantial vegetation vigor, especially in the eastern part of North America, Europe and Asia. During this same month vegetation vigor persists (though at a reduced level) in the Southern Hemisphere in South America, Africa, and South Asia in a pattern similar to that observed in January.
3. After looking at individual areas, invite students to compare the two months.
   - July shows a much higher total value because there is substantial vigor in both hemispheres.
   - You can quantify how much higher July is than January using the global mean values listed on the visualization. These mean values show approximately a fifty-percent rise: from 0.16 in January to 0.29 in July.
   - Ask students to speculate why the Northern Hemisphere's summer (July) is so much more productive globally than the Southern Hemisphere's summer (January). One important part of the answer is that the Northern Hemisphere experiences a sharper seasonal change than the Southern because most of the land on Earth is located in the North, and land is more easily heated and cooled than is water. However, another part of the answer lies in their distinctive land covers; some plants, such as trees in the rain forests of the Southern Hemisphere, stay green all year. Thus, the vigor of different land covers can change significantly during the year. Just how much they change can be seen using Figure EA-P6-1b, Seasonal Change: July minus January, as described below.

Visualizing Amount of Seasonal Change

In order to see the influence of climate on vegetation vigor, discuss the visualization in Figure EA-P6-1b that shows the result of subtracting vigor values in July from values in January. This visualization makes explicit how much change takes place and where it happens.

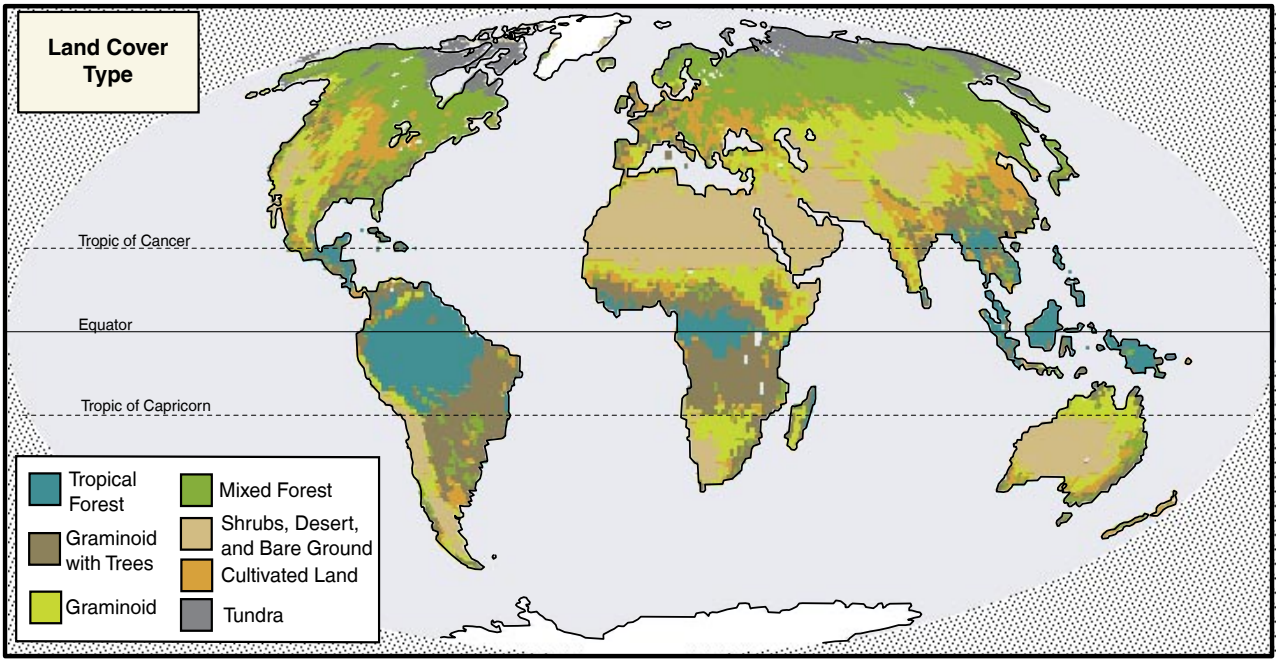

Figure EA-P6-1a: Land Cover Type

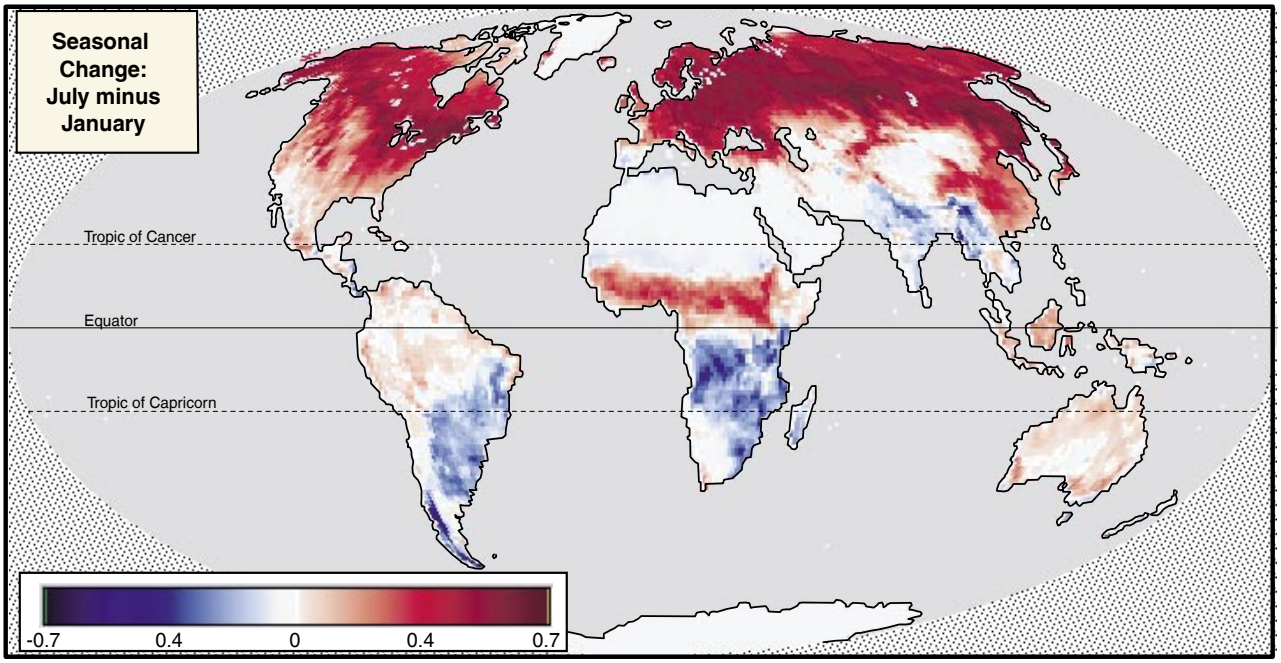

Figure EA-P6-1b: Seasonal Change: July Minus January

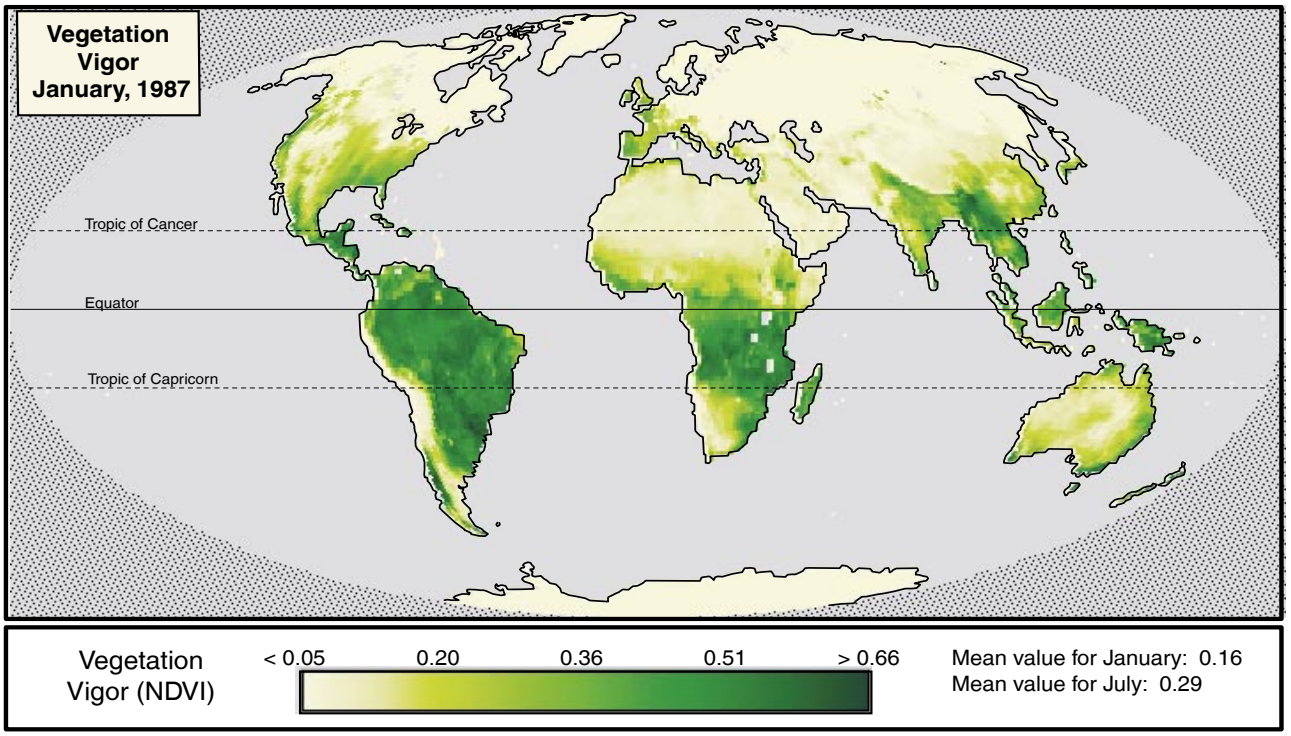

Figure EA-P6-2a: Vegetation Vigor, January, 1987

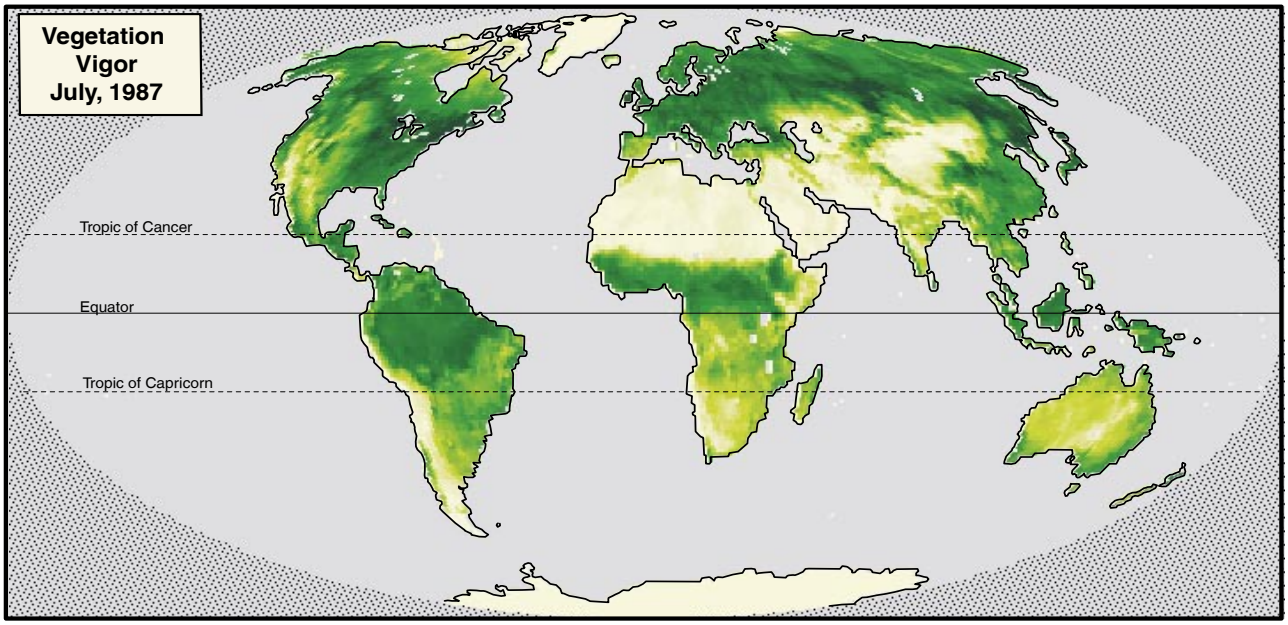

Figure EA-P6-2b: Vegetation Vigor, July, 1987

Step 2. Group Problem-Solving

The class discussion emphasizes global and hemispheric differences. In group problem-solving students will investigate vegetation vigor at a regional level of detail. They will characterize regions based on their annual pattern of vegetation vigor and thereby determine the predominant land cover for that region. Students will use an X-Y graph of monthly vegetation vigor and a visualization flip book that shows changes in vegetation vigor, by region, over a twelve-month period.

Hand out the *Work Sheets* to each group. Hand out the two flip book pages (one with even-numbered months, one with odd-numbered ones) to each student.

- Have each student cut out the monthly vegetation vigor visualizations from the two pages and assemble them into a flip book. (To reduce the number of copies needed, the activity can be completed using only one of the pages, showing every other month.)
- Students will use the vegetation vigor flip book to look at change over time in specific regions. The shades of gray in the flip book correspond to values on the graph. The students' task is to extract information from the graph and combine it with both the flip book information and land cover descriptions to determine which land cover type goes with which graph.
- The *Work Sheet* asks students to explain their choice. Ask students to be sure to use evidence from the flip book and land cover descriptions in their explanations.

Step 3. Group Presentations

Bring the students back together for a discussion of the results. Emphasize the important differences between the ecosystem dynamics of the regions, and suggest factors that might affect differences in vigor for different land covers. As students present their answers, watch for opportunities to hone their abilities to present ideas with sufficient justification. While students are characterizing regions, it is easy for them to focus only on finding the right answer (perhaps by using a process of elimination) and to not think about the reason they were able to determine the land cover type. When

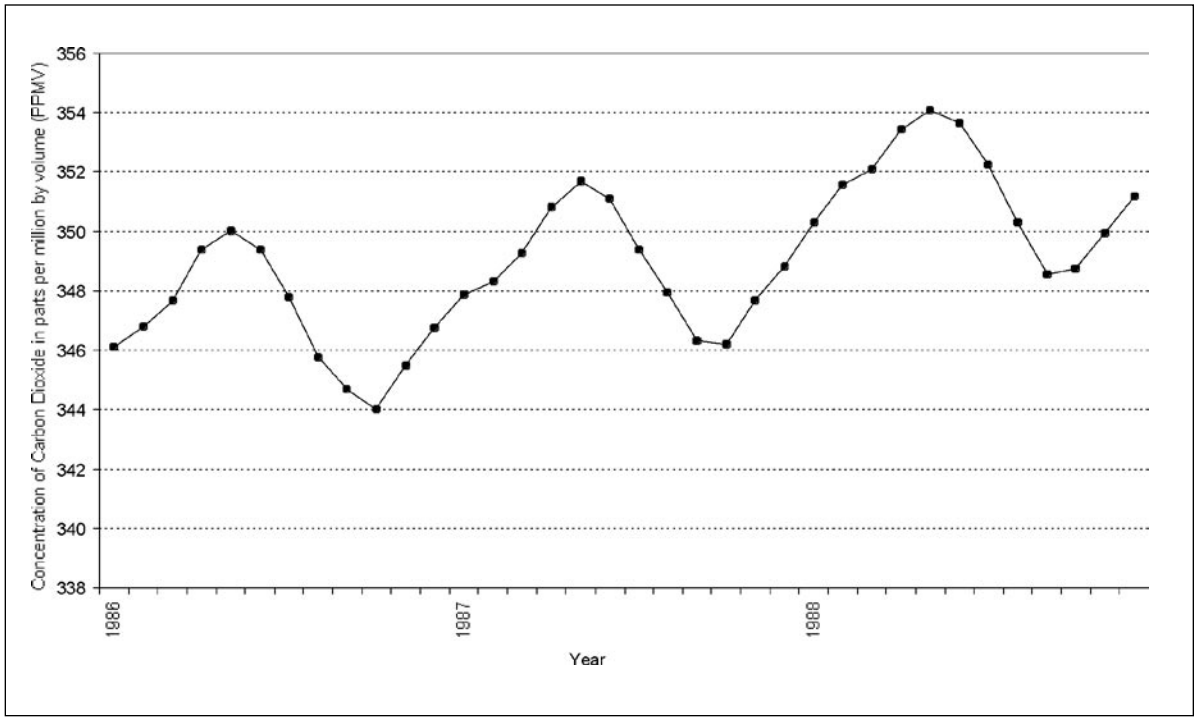

Figure EA-P6-3: Atmospheric Carbon Dioxide Concentration, Mauna Loa Observatory, Hawaii

the students engage in discussion about their answers, they need to provide good evidence of why their answer is correct.

Further Investigations

The global occurrence of green-up and green-down causes an annual fluctuation in the amount of carbon in the atmosphere. This fluctuation occurs because vegetation—like all forms of life on Earth—is made partly of carbon. When plants grow, they take carbon dioxide out of the atmosphere. When plants decay, they release carbon dioxide into the atmosphere. If the amount of vegetation declines, less carbon dioxide is removed from the atmosphere. The graph in Figure EA-P6-3 shows atmospheric carbon dioxide per month for 3 years. Although the measurement is taken from only one location, it provides a global measure because of efficient mixing within the atmosphere. There are a number of interesting patterns to explore in this graph. Why is the decline so much faster than the rise? Why is the peak value of each succeeding year higher than that in the previous one?

Resources

You can analyze a large number of vegetation vigor visualizations using the GLOBE Visualization Server. The "Image Spreadsheet" option allows these visualizations to be further analyzed in relationship to other variables (e.g., temperature). The GLOBE Earth System poster provides an example of a spreadsheet of this sort in which vegetation vigor is contrasted with several other climatic variables. Finally, see the *Match the Biome* activity on the GLOBE Web Server (under News and Events). This activity asks students to connect climatic diagrams showing temperature and precipitation with land covers depicted in photographs.

Global Patterns in Green-Up and Green-Down

Work Sheet

Names: _____

Directions: Name the Land Cover

This activity will help you investigate vegetation vigor at a regional level. You will use an X-Y graph of monthly vegetation vigor and a visualization flip book that shows changes in vegetation vigor, by region, over a twelve-month period. From the graph, you will find the months in which each region has its growing season and how much the vegetation grows compared to other regions. You will then match the data from the X-Y graph to the vegetation vigor visualization in order to name the dominant land cover for that region.

1. Assemble the vegetation vigor flip book by cutting out each month and putting the pages in order from January to December. Using the Land Cover Locations map, look at how each region changes throughout the year. To begin, pick one region and one month, and use the flip book scale to determine the value of vigor in that month for that region. Repeat this for each region.

2. There are text descriptions of the land covers that you can use to understand how the vegetation changes in the map areas over one year.

3. Each line on the Vegetation Vigor graph represents one of the land cover locations. Your task is to name the land cover that each line corresponds to using data from the graph, the land cover descriptions, and the flip book. Use the following steps to do this.

Maximum and Minimum Vegetation Vigor: For each line on the graph, find the months in which the **maximum** and **minimum** values of vegetation vigor occur. Estimate the value of vigor in those months to the nearest 0.05. Record your results. You can get a clue to the answer using the flip book and its scale. For the maximum value you recorded, find that shade on the flip book scale and try to locate it in one of the regions.

Change: Another clue comes from the amount of change in the vigor over the year. Look at how much the line changes or stays level. Compute the value of the change in vigor by subtracting minimum vegetation vigor from the maximum value. Look again at the flip book. Which regions change a lot over the months? Which stay the same?

Growing Season: Knowing when a dramatic change occurs, such as green-up or green-down, can help you name the land cover. The graph shows the months of green-up and green-down: look for months in which the vegetation vigor value starts to increase from a low value (green-up) and decrease from a high value (green-down). Record the values you find for green-up and green-down.

Land Cover: Now you have enough clues to name the land cover. Be sure to explain your choice using evidence from the clues. Describe the clues from the graph, the flip book, and the land cover description.

Symbol	Maximum Vegetation Vigor	Minimum Vegetation Vigor	Change	Growing Season
○——○	Month: Value:	Month: Value:		
Land Cover:	**Explanation:**			

Symbol	Maximum Vegetation Vigor	Minimum Vegetation Vigor	Change	Growing Season
□——□	Month: Value:	Month: Value:		
Land Cover:	**Explanation:**			

Symbol	Maximum Vegetation Vigor	Minimum Vegetation Vigor	Change	Growing Season
▲——▲	Month: Value:	Month: Value:		
Land Cover:	**Explanation:**			

Symbol	Maximum Vegetation Vigor	Minimum Vegetation Vigor	Change	Growing Season
△——△	Month: Value:	Month: Value:		
Land Cover:	**Explanation:**			

Symbol	Maximum Vegetation Vigor	Minimum Vegetation Vigor	Change	Growing Season
●——●	Month: Value:	Month: Value:		
Land Cover:	**Explanation:**			

Global Green-Up and Green-Down Work Sheet

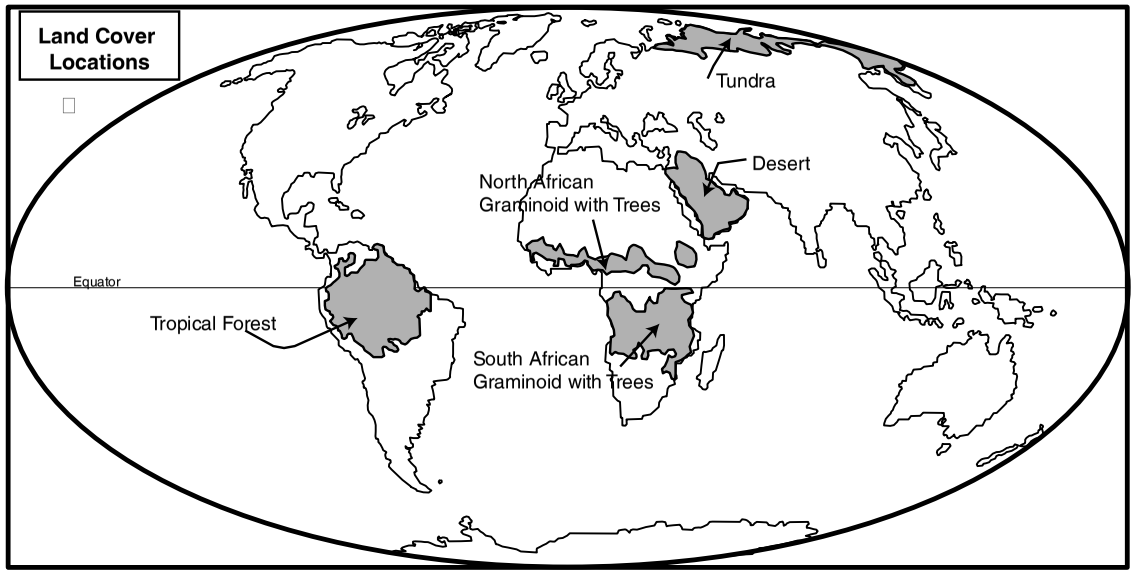

Flip Book Scale: Vegetation Vigor (NDVI) Value

0.05 — 0.36 — 0.66

Land Cover Descriptions

Tundra: High latitude treeless plains that occur in harsh climates of low rainfall and low average temperature.

Tropical Forest: Tropical latitude ecosystem dominated by broadleaf evergreen trees.

Desert: Ecology limited by extremely low annual rainfall and sparse, low vegetation.

North African Graminoid with Trees: A moderately dry ecosystem dominated by grasslands and small trees.

South African Graminoid with Trees: A moderately dry ecosystem dominated by grasslands and small trees.

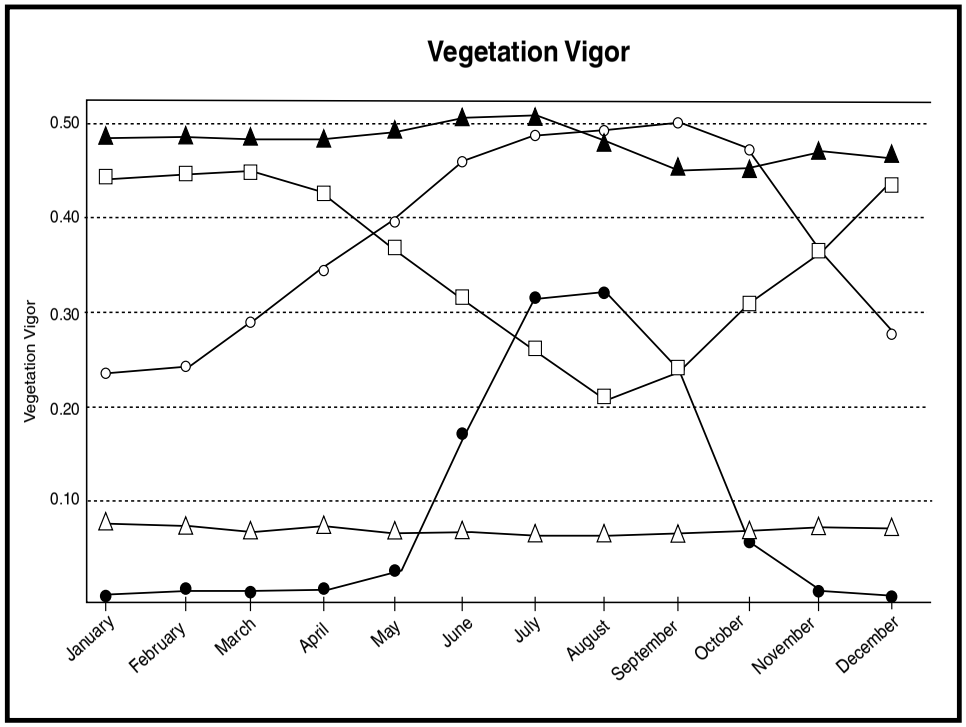

Work Sheet: Odd Months

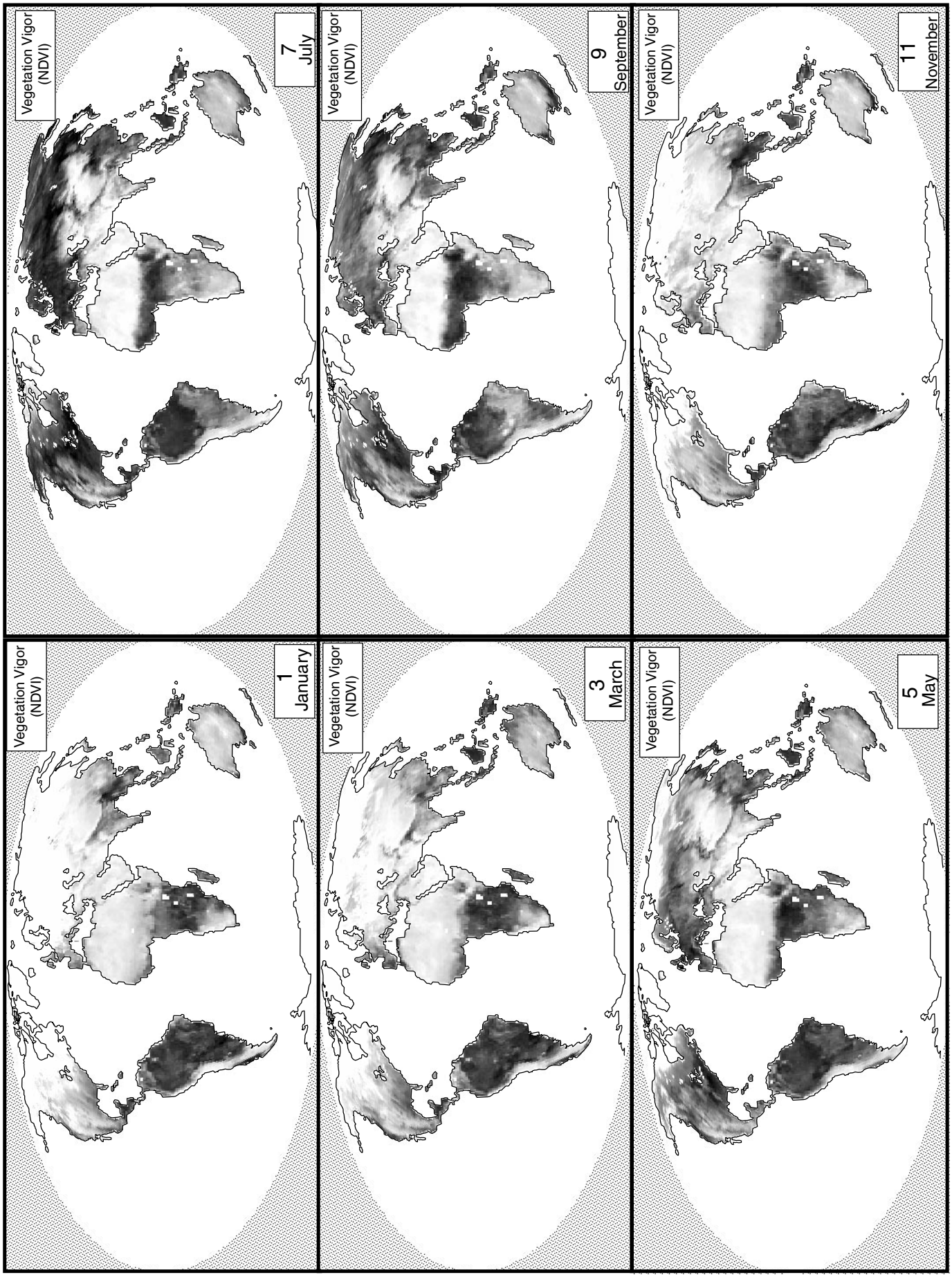

Work Sheet: Even Months

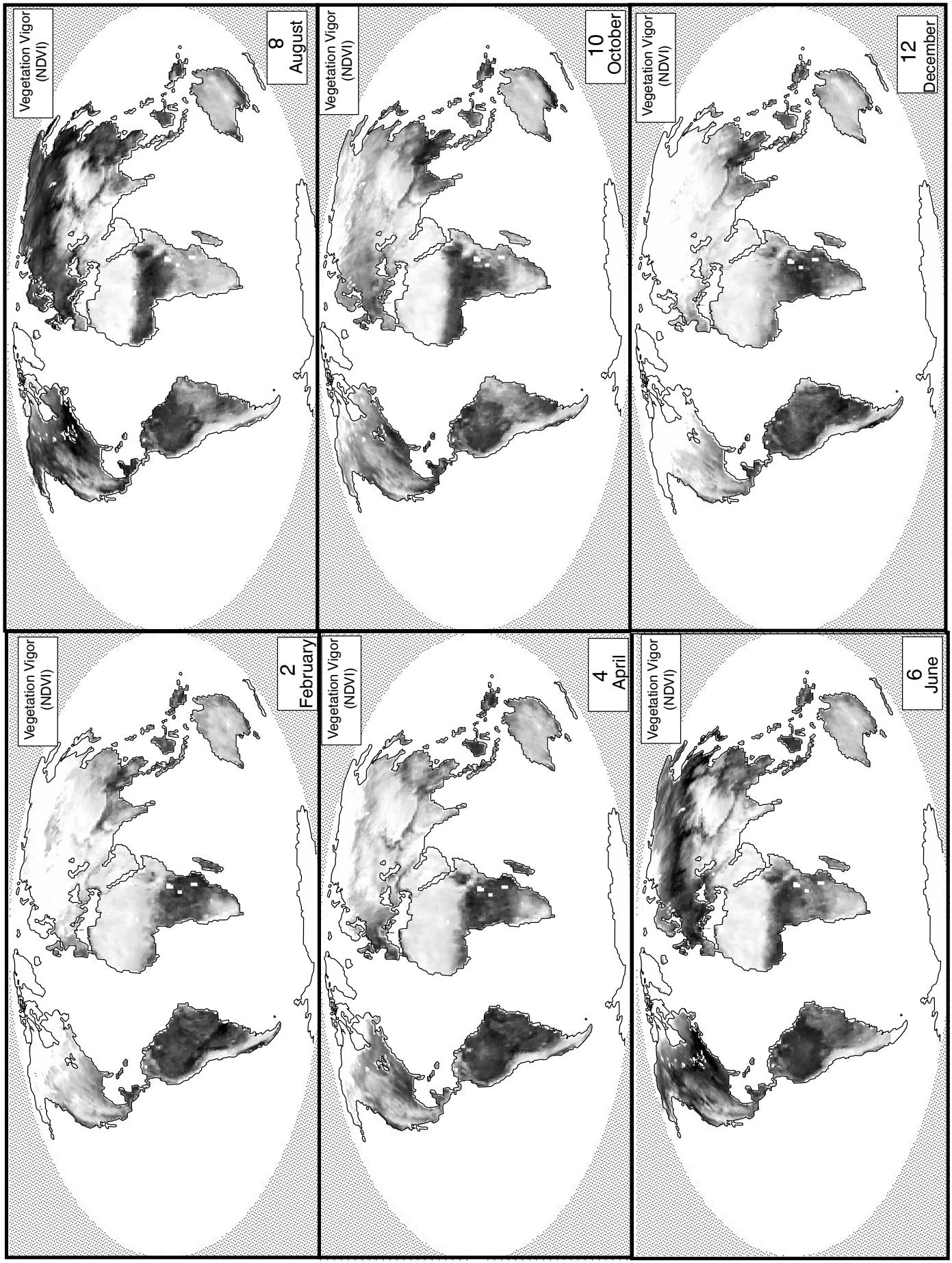

Global Patterns in Green-Up and Green-Down

Rubric

For each criterion, evaluate student work using the following score levels and standards.

3 = Shows clear evidence of achieving or exceeding desired performance

2 = Mainly achieves desired performance

1 = Achieves some parts of the performance, but needs improvement

0 = Answer is blank, entirely arbitrary or inappropriate

1. Fill out the table with observations from the X-Y graph for maximum vegetation vigor, minimum vegetation vigor, change, and growing season.

Score Level	Description
3	The table is filled out with correct observations from the graph (see student example). For some, such as the darkened triangles (third row) and empty triangles (fourth row), there is little distinction between the maximum and minimum values, or, as with the darkened circles (bottom row) the minimum values are all similar. In these cases there is no one correct answer. A student may select one of these similar months for a low or a high, but the key point is that they identify a very small value for Change.
2	The table is completely filled out. Most of the values are correct. Student may not have rounded the numbers correctly.
1	Table is mainly filled out. Many of the values are correct or close to correct.
0	Table not filled out, too sloppy to read, or the majority of the values are arbitrary.

2. Complete the table with observations from the graph, table and flip book (score individually for each land cover assignment).

Score Level	Description
3	The land cover is correctly filled out and the explanation provides a complete evidence-based justification: it describes the line in the graph, references the land cover in the flip book, and makes a comparison to other land covers/lines or offers other explanations of why this is a sensible choice.
2	The land cover is correctly filled out but the explanation provides only partial justification of the choice or provides logical justification without evidence from the materials consulted. Alternatively, the chosen land cover is incorrect, but the explanation provides a reasonable justification for the selection.
1	The land cover is incorrectly filled out and the explanation is present but insufficient, offering minimal evidence or logical argument.
0	Land cover is not filled out, or is incorrect. Logical explanation is omitted.

Symbol	Maximum Vegetation Vigor	Minimum Vegetation Vigor	Change	Growing Season
○——○	Month: *September* Value: *0.50*	Month: *January* Value: *0.25*	*0.25*	*January to September*
Land Cover: *North African Graminoid with Trees*	Explanation: *This one is pretty much the opposite of the South African graminoid with trees, and it is the only one that gets as dark as the tropical forest in the flip book. It has its summer when North America has its summer, so it gets greenest in that hemisphere's summer (June-*			

Symbol	Maximum Vegetation Vigor	Minimum Vegetation Vigor	Change	Growing Season
□——□	Month: *March* Value: *0.45*	Month: *August* Value: *0.20*	*0.25*	*September to March*
Land Cover: *South African Graminoid with Trees*	**Explanation:** *This is the only one with its peak is in the Southern Hemisphere's summer, so it has to be in the Southern Hemisphere. The flip book also shows this area as getting dark (high vegetation vigor) during January to March. It also stays pretty dark all year (compared to the desert). It is the opposite of the North African graminoid with trees line.*			

Symbol	Maximum Vegetation Vigor	Minimum Vegetation Vigor	Change	Growing Season
▲——▲	Month: *July* Value: *0.50*	Month: *September* Value: *0.45*	*0.05*	*October to July*
Land Cover: *Tropical Forest*	**Explanation:** *This one has the highest overall values and it stays very high all year in the flip book and the graph. It is the highest (almost) all year in the graph. This makes sense since it is near the equator so it doesn't get summers or winters.*			

Symbol	Maximum Vegetation Vigor	Minimum Vegetation Vigor	Change	Growing Season
△——△	Month: *January* Value: *0.05*	Month: *May* Value: *0.05*	*0.0*	*There isn't really one.*
Land Cover: *Desert*	**Explanation:** *This is the only one on the flip book that stays white all year long. This means that the values are really low all year, probably because there isn't very much vegetation to grow. It is really low on the graph too. It is probably higher than the tundra for part of the year because it does have something growing in the winter, while the tundra is ice.*			

Symbol	Maximum Vegetation Vigor	Minimum Vegetation Vigor	Change	Growing Season
●——●	Month: *August* Value: *0.30*	Month: *January, December* Value: *0.0*	*0.30*	*April to August*
Land Cover: *Tundra*	**Explanation:** *This line has the largest change of all the lines. It has no vegetation vigor until April (it is white in the flip book), then it gets very dark very quickly, then turns white again. This makes sense for it to be so far north, because the growing season there is very short. Its highest value never reaches as high as the tropical forest, and for the time that it is very high (July, August), it is darker in the flip book than the South African graminoid with trees.*			