• Counting on 5 – 10 •

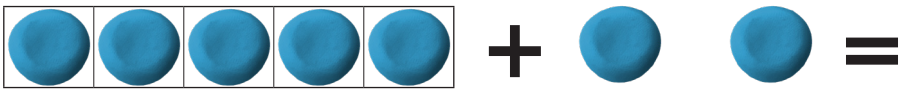

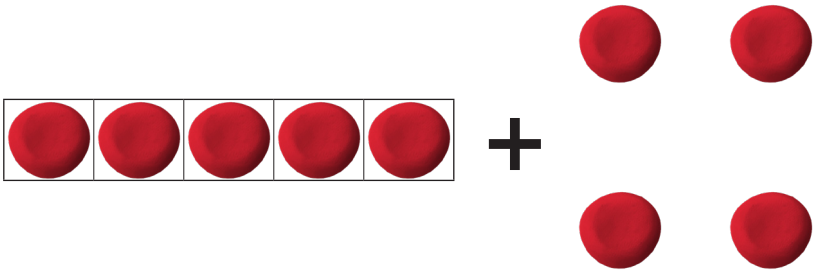

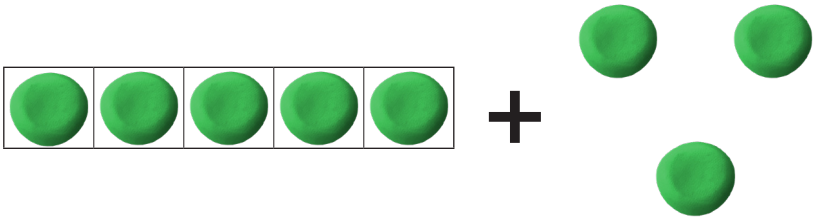

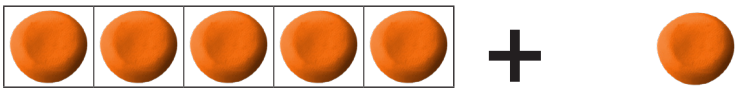

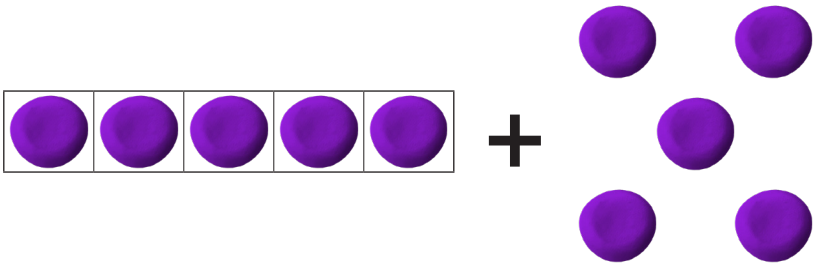

Count on.